Assignment:7 Date: 24/8/21 Subject: Mathematics

Class: 2 Teacher: KalpanaBawa

Lesson Shapes and Patterns

Q1:

Circle the correct answer for each of the followings.

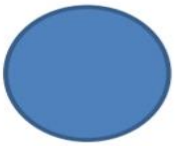	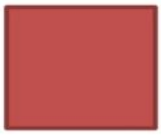	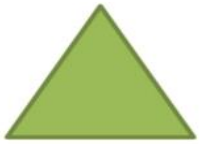
Rectangle / Circle / Triangle	Rectangle / Circle / Square	Square / Circle / Triangle
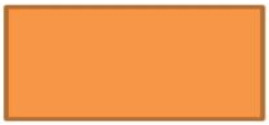	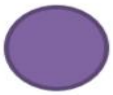	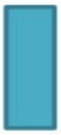
Circle / Rectangle / Triangle	Rectangle / Square / Circle	Square / Circle / Rectangle
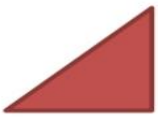	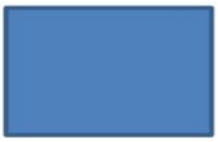	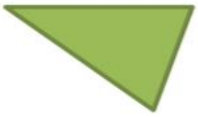
Triangle / Rectangle / Circle	Circle / Rectangle / Triangle	Square / Triangle / Rectangle
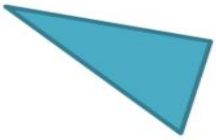	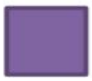	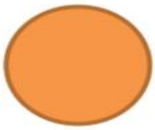
Circle / Rectangle / Triangle	Square / Rectangle / Circle	Square / Circle / Triangle

Q2:

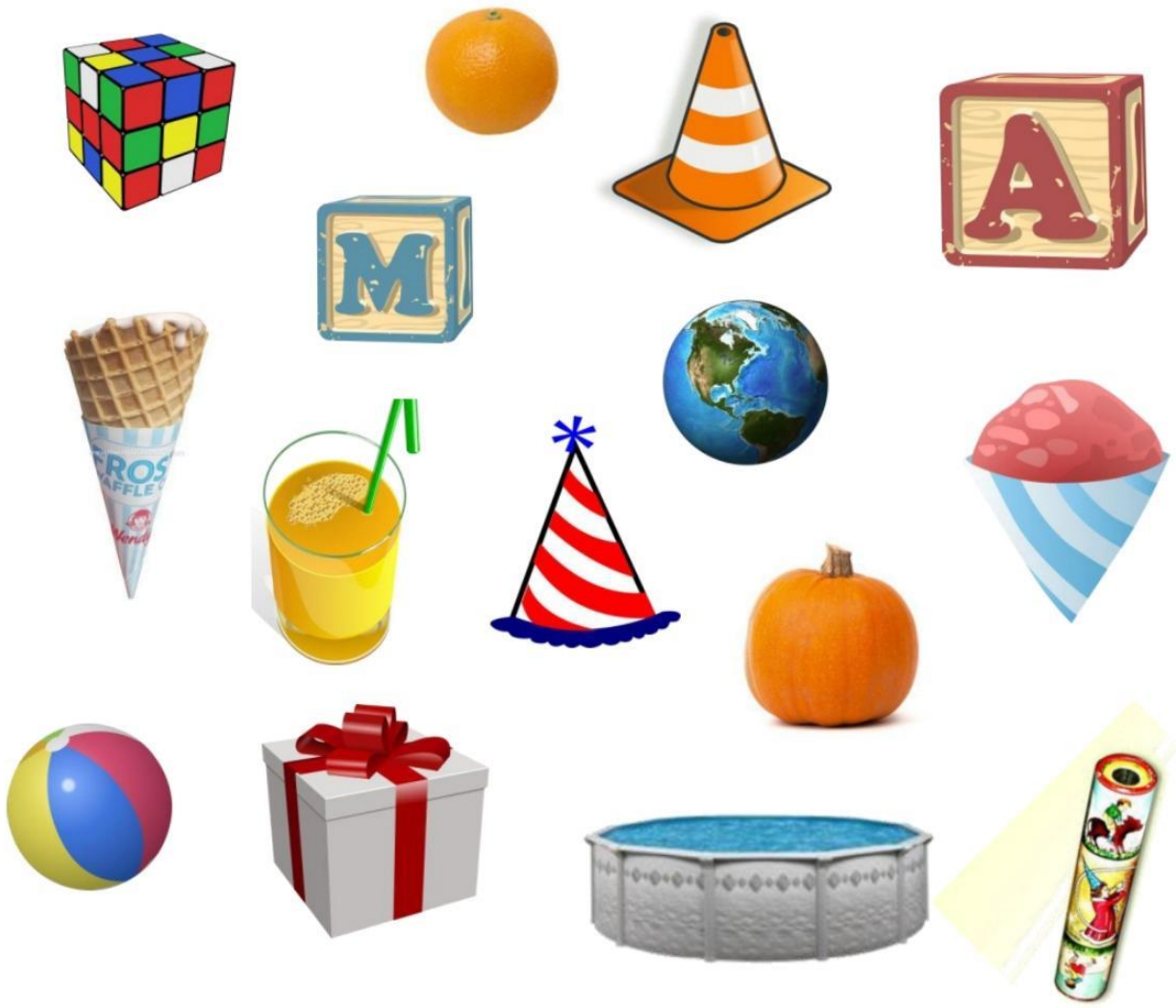

Draw a **red** circle around all the objects that are **cones**.

Draw a **blue** circle around all the objects that are **cubes**.

Draw a **green** circle around all the objects that are **spheres**.

Draw an **orange** circle around all the objects that are **cylinders**.

Q3:

Q4:

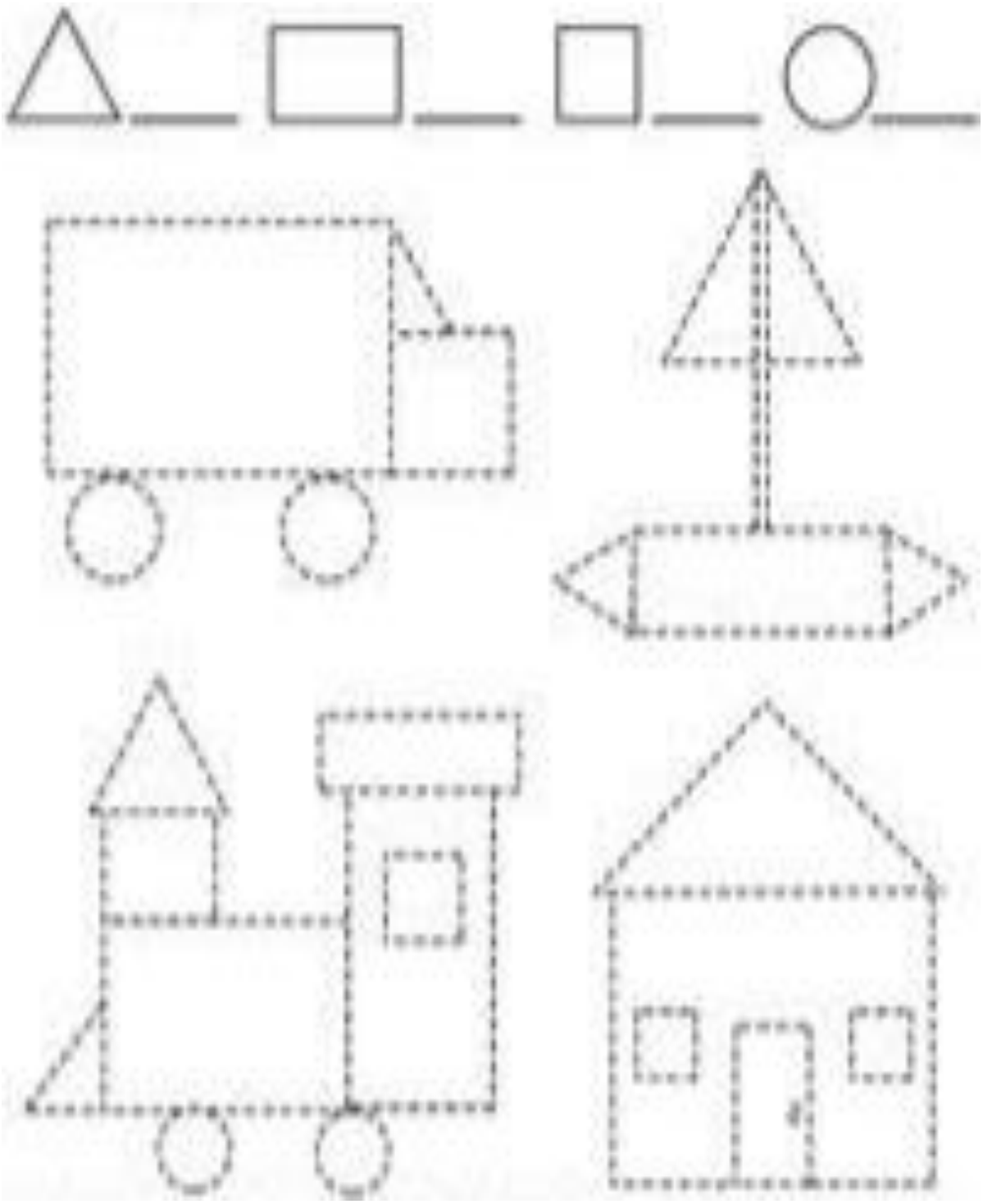

colour triangles green ,rectangles red , square blue and circle yellow. Count each shape and Write in the blank :

Q4:

Roll and Slide

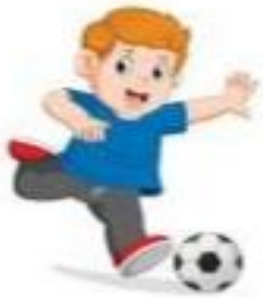

Rolling

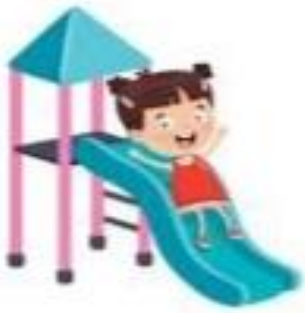

Sliding

Identify and write each object that can roll or slide. One has been done for you.

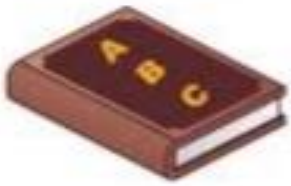

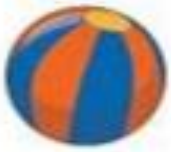

Roll

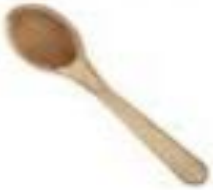

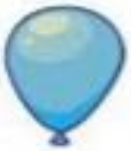

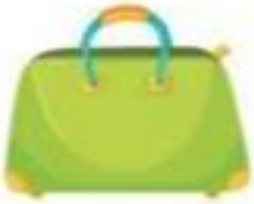

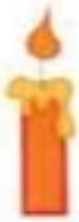

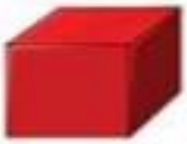

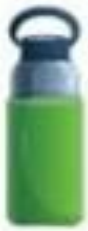

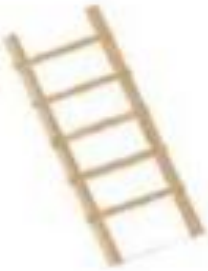

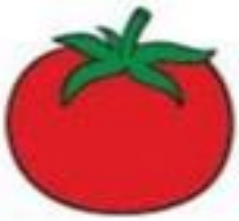

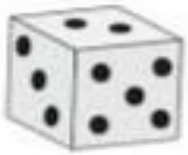

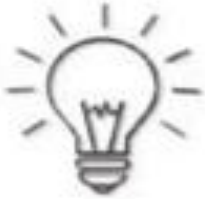